Name _____

Enrichment
7-6

Geometric Patterns

Use objects or draw pictures to solve these problems.

1.

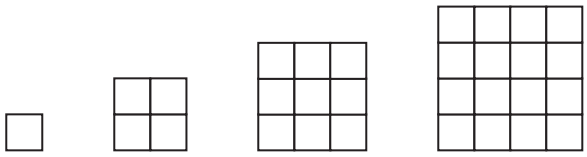

If you continued this pattern, how many cubes would be in the sixth figure? Make a drawing to show what the figure would look like.

_____

2.

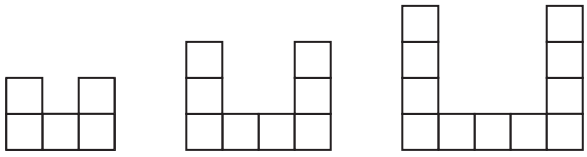

If you continued this pattern, how many cubes would be in the next figure? Make a drawing to show what the figure would look like.

_____

3.

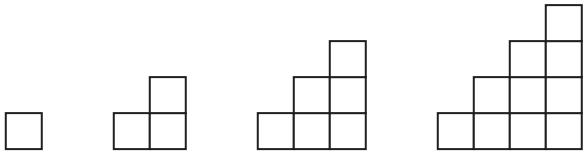

If you continued this pattern, how many cubes would be in the sixth figure? Make a drawing to show what the figure would look like.

_____

4.

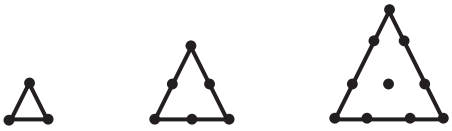

If you continued this pattern, how many dots would be in the next figure? Make a drawing to show what the figure would look like.

_____

Copyright © Pearson Education, Inc., or its affiliates. All Rights Reserved.